Name: 11/2/2008

Show the time for each clock.

1.

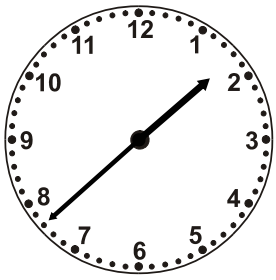

2.

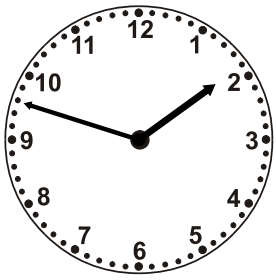

3.

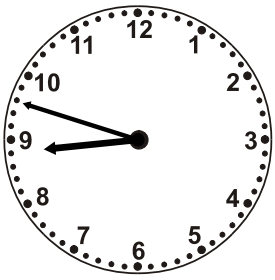

4.

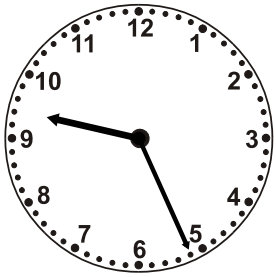

5.

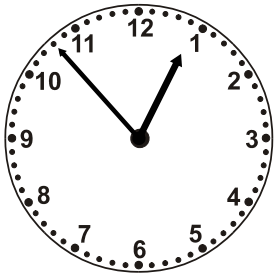

6.

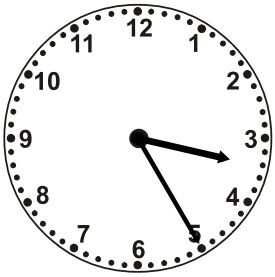

7.

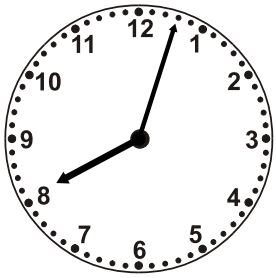

8.

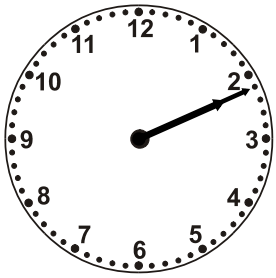

9.

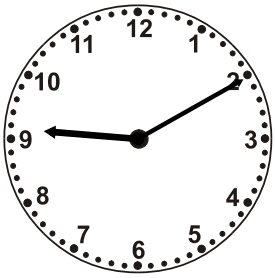

10.

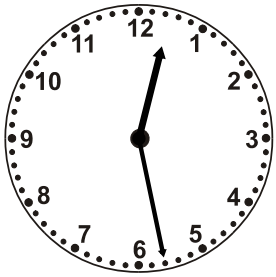

Show the time for each clock.

11.

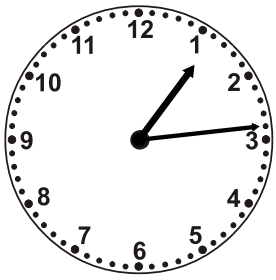

12.

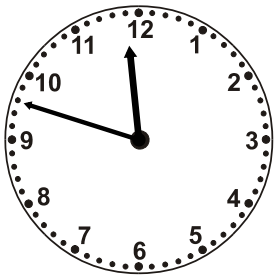

13.

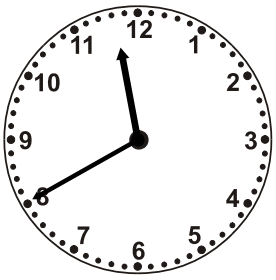

14.

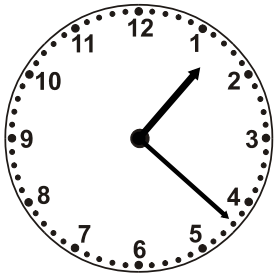

15.

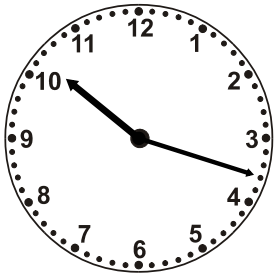

16.

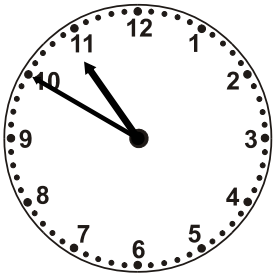

17.

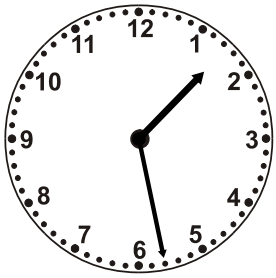

18.

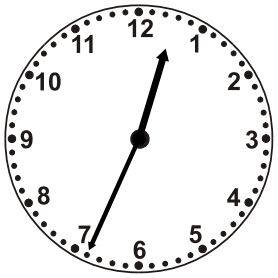

19.

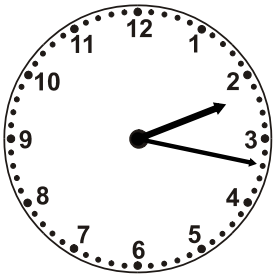

20.

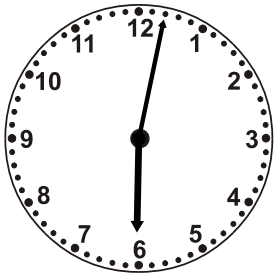

Show the time for each clock.

21.

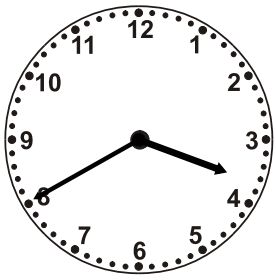

22.

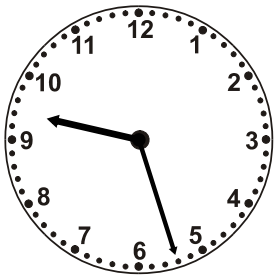

23.

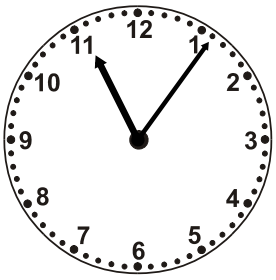

24.

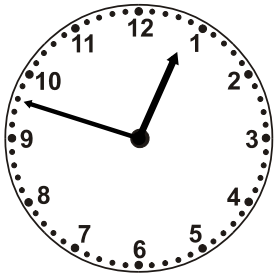

25.

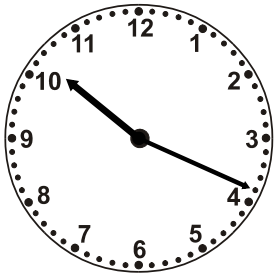

26.

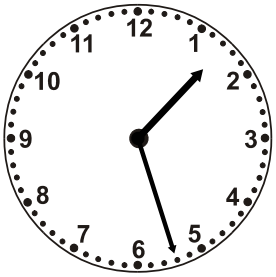

27.

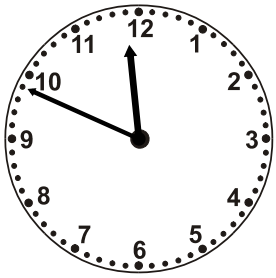

28.

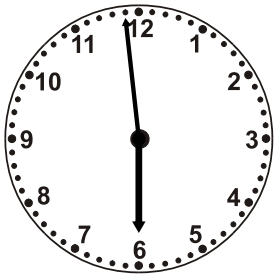

29.

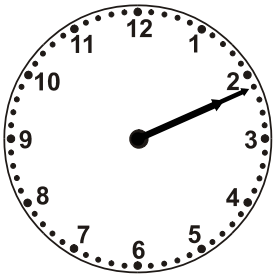

30.

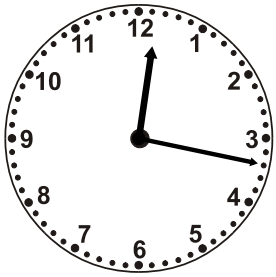

Show the time for each clock.

31.

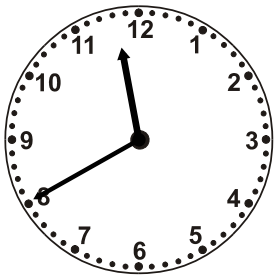

32.

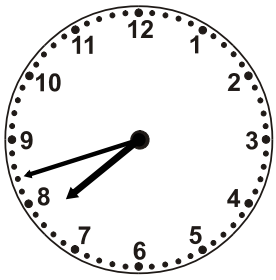

33.

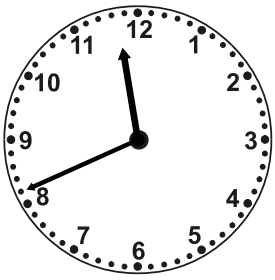

34.

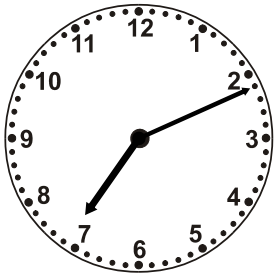

35.

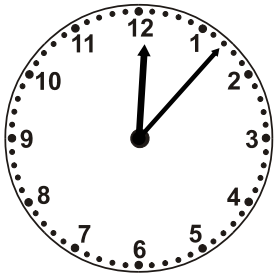

36.

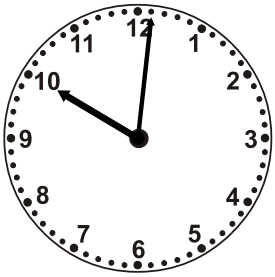

37.

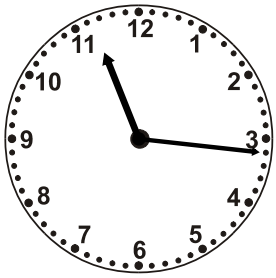

38.

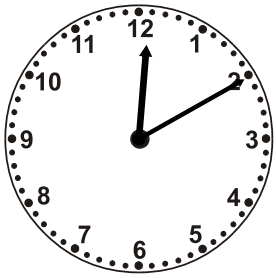

39.

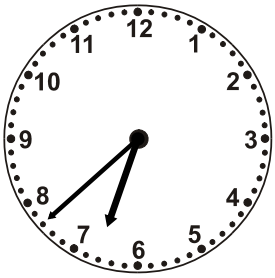

40.

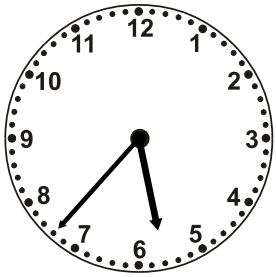

Show the time for each clock.

41.

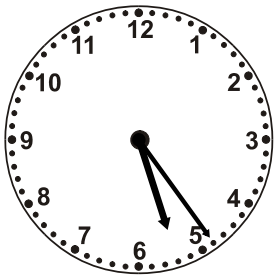

42.

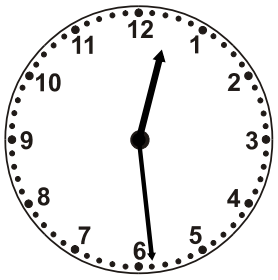

43.

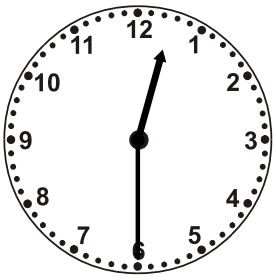

44.

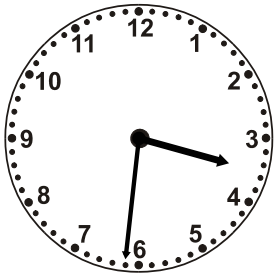

45.

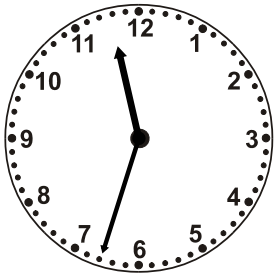

46.

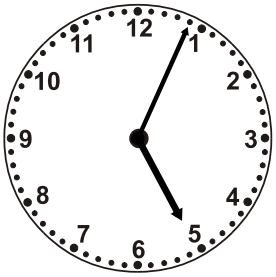

47.

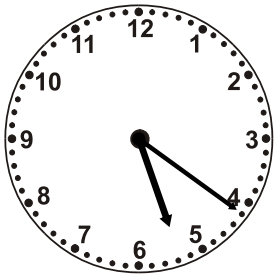

48.

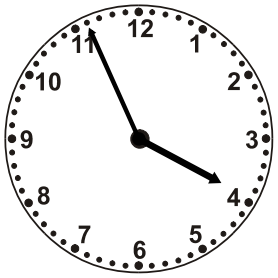

49.

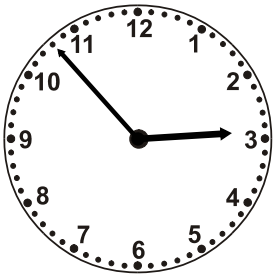

50.

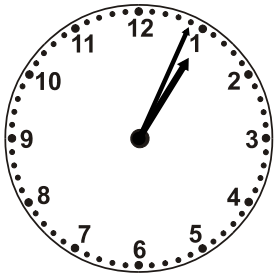

Draw the clock hands to show the passage of time.

51.

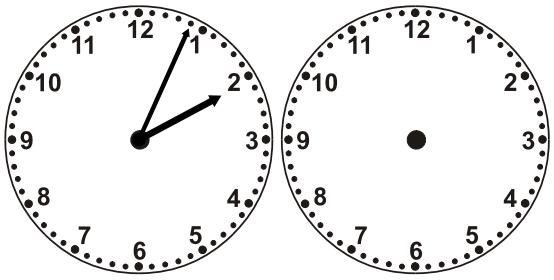

What time will it be in 2 hours 57 minutes?

52.

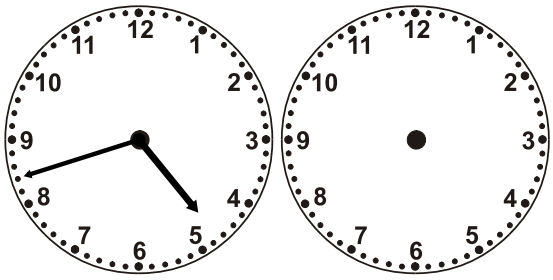

What time will it be in 4 hours 26 minutes?

53.

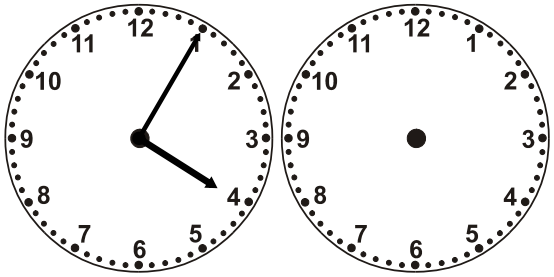

What time will it be in 4 hours 35 minutes?

54.

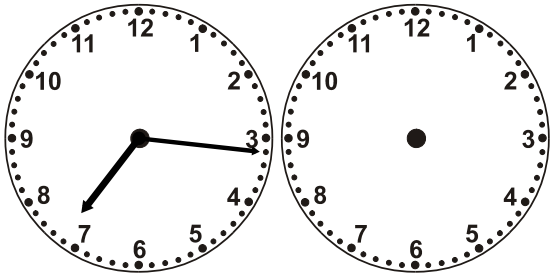

What time will it be in 4 hours 21 minutes?

55.

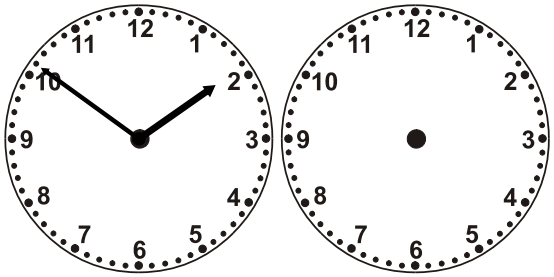

What time will it be in 4 hours 8 minutes?

56.

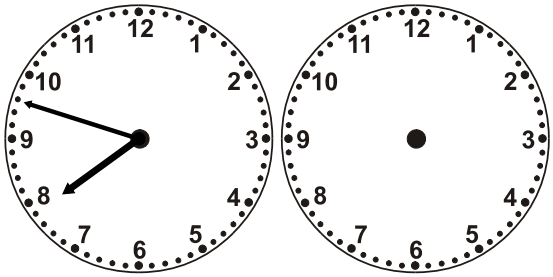

What time will it be in 2 hours 0 minutes?

57.

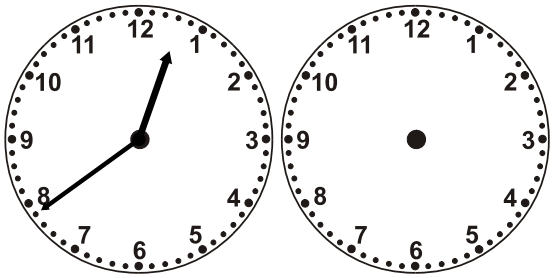

What time will it be in 4 hours 46 minutes?

58.

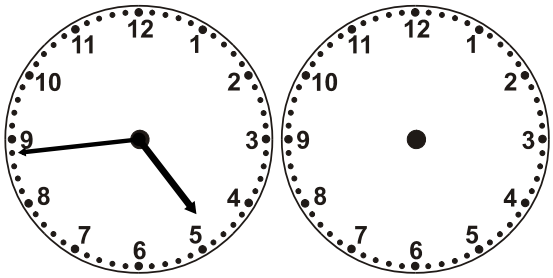

What time will it be in 5 hours 31 minutes?

59.

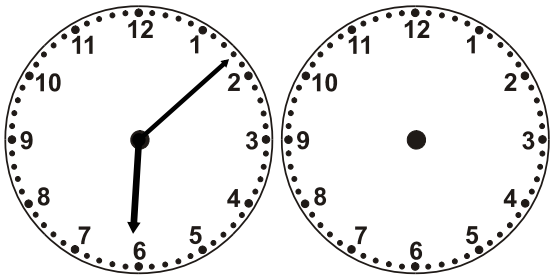

What time will it be in 2 hours 25 minutes?

60.

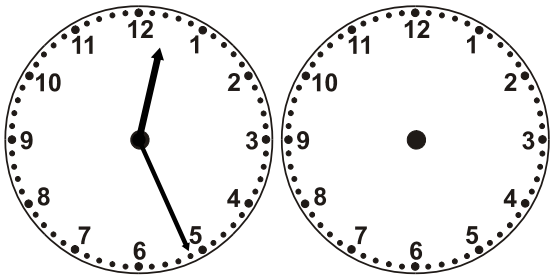

What time will it be in 5 hours 58 minutes?

Draw the clock hands to show the passage of time.

61.

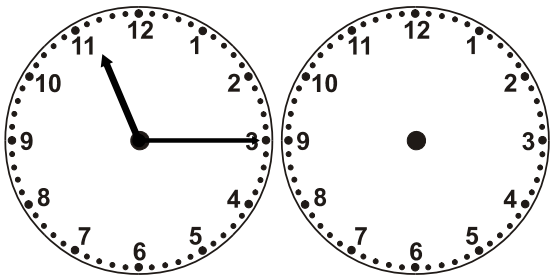

What time will it be in 3 hours 6 minutes?

62.

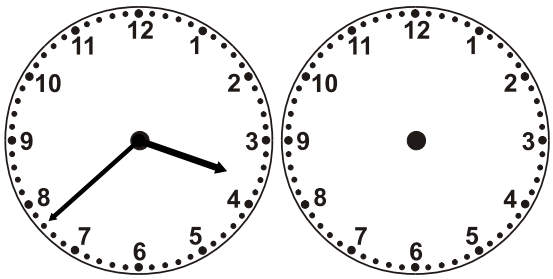

What time will it be in 5 hours 38 minutes?

63.

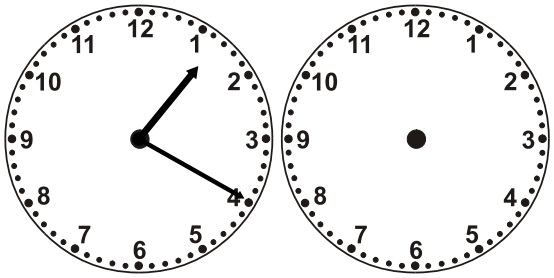

What time will it be in 3 hours 3 minutes?

64.

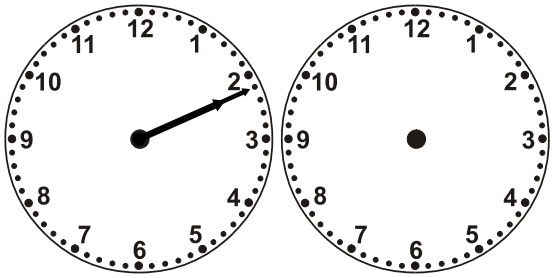

What time will it be in 4 hours 45 minutes?

65.

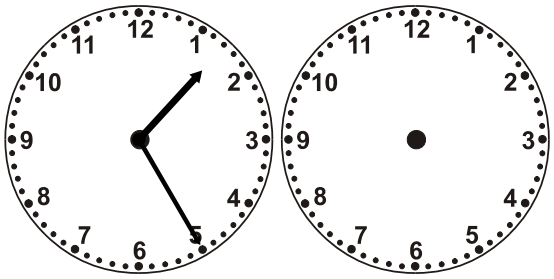

What time will it be in 4 hours 14 minutes?

66.

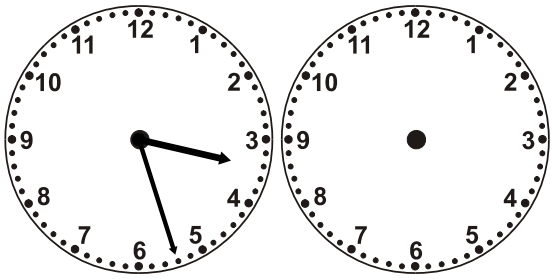

What time will it be in 4 hours 12 minutes?

67.

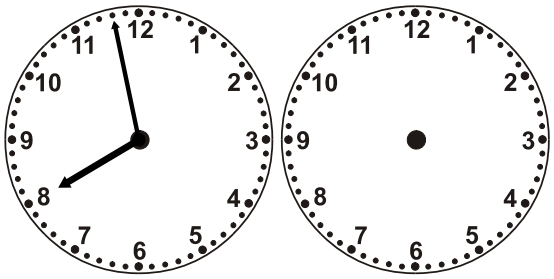

What time will it be in 4 hours 23 minutes?

68.

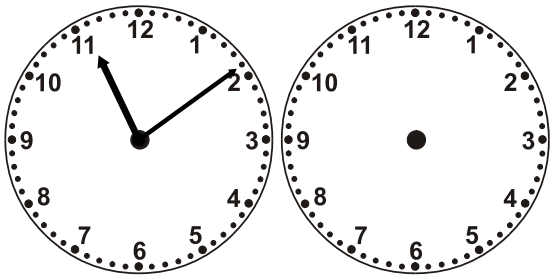

What time will it be in 5 hours 43 minutes?

69.

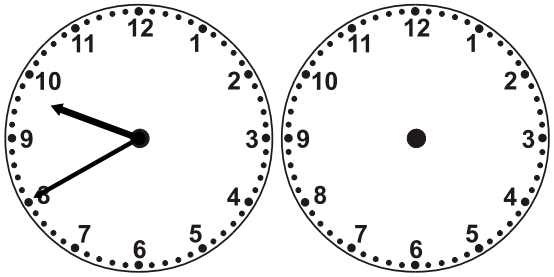

What time will it be in 5 hours 13 minutes?

70.

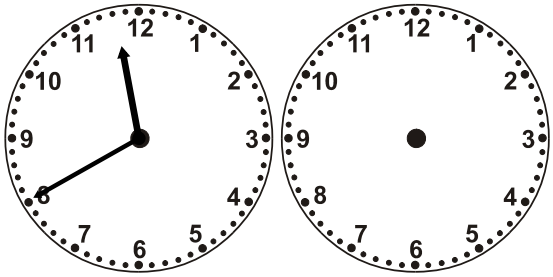

What time will it be in 1 hour 35 minutes?

Draw the clock hands to show the passage of time.

71.

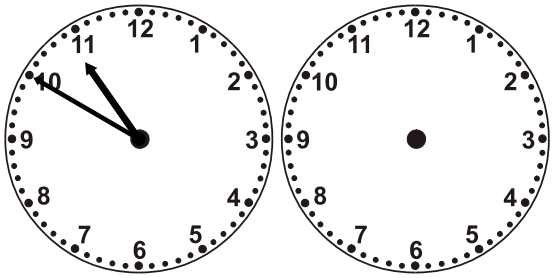

What time will it be in 1 hour 22 minutes?

72.

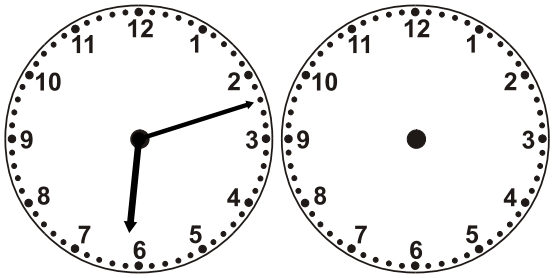

What time will it be in 1 hour 41 minutes?

73.

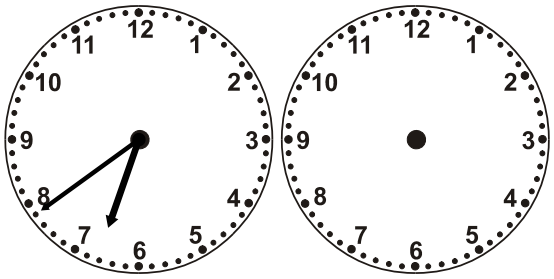

What time will it be in 5 hours 8 minutes?

74.

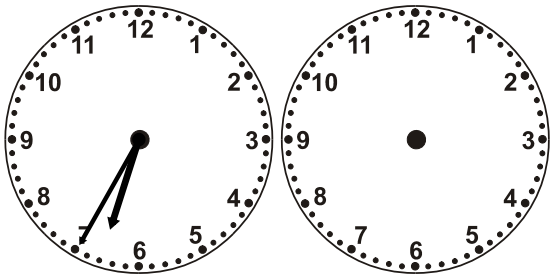

What time will it be in 2 hours 1 minute?

75.

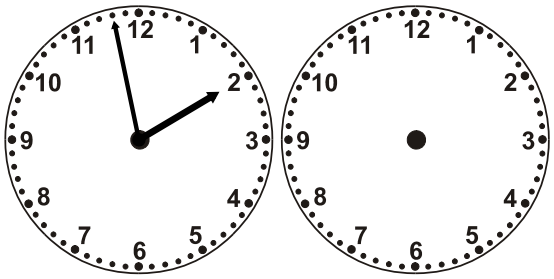

What time will it be in 1 hour 6 minutes?

76.

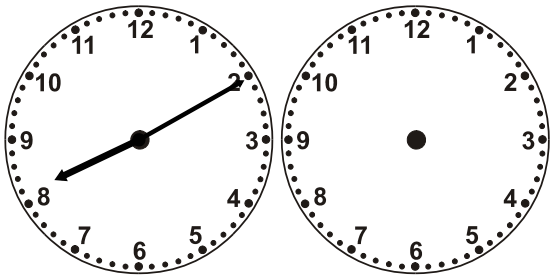

What time will it be in 2 hours 6 minutes?

77.

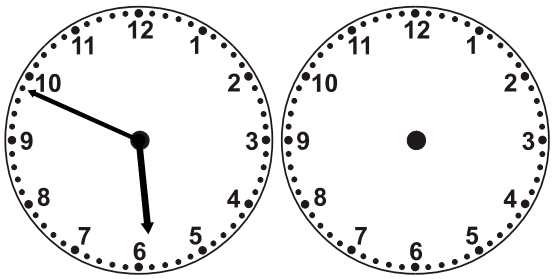

What time will it be in 2 hours 5 minutes?

78.

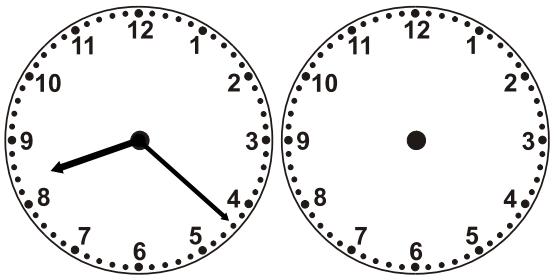

What time will it be in 5 hours 36 minutes?

79.

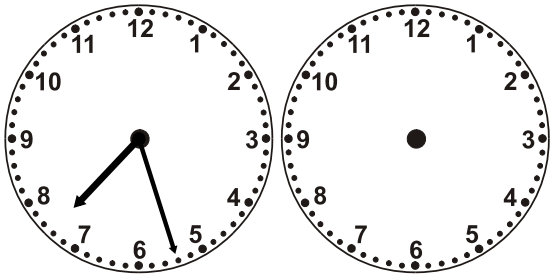

What time will it be in 3 hours 31 minutes?

80.

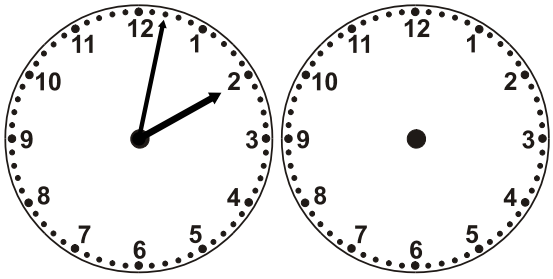

What time will it be in 2 hours 48 minutes?

Draw the clock hands to show the passage of time.

81.

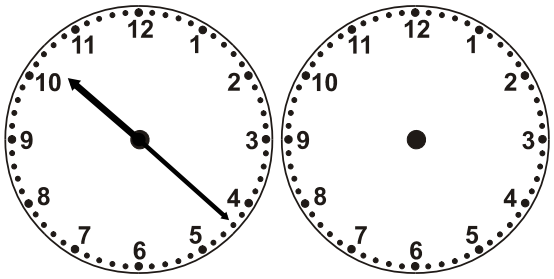

What time will it be in 3 hours 33 minutes?

82.

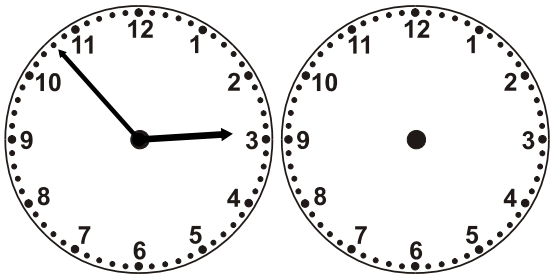

What time will it be in 4 hours 55 minutes?

83.

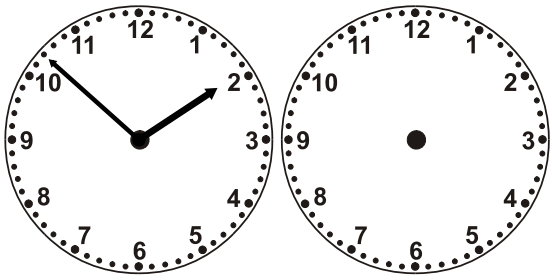

What time will it be in 5 hours 12 minutes?

84.

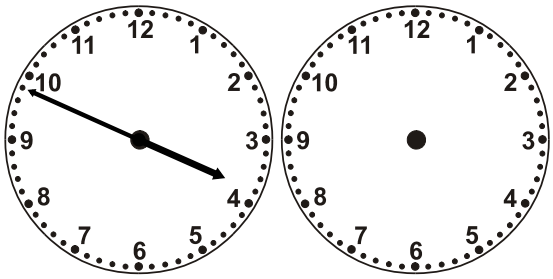

What time will it be in 1 hour 29 minutes?

85.

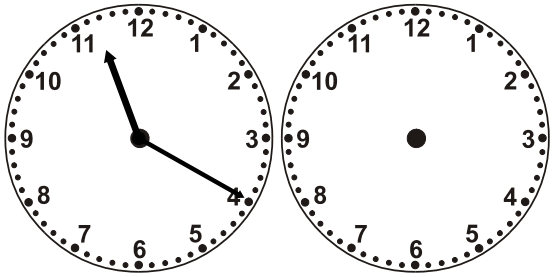

What time will it be in 4 hours 9 minutes?

86.

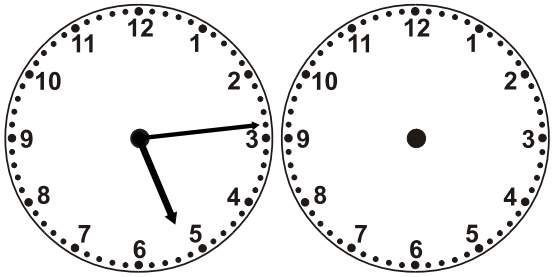

What time will it be in 4 hours 58 minutes?

87.

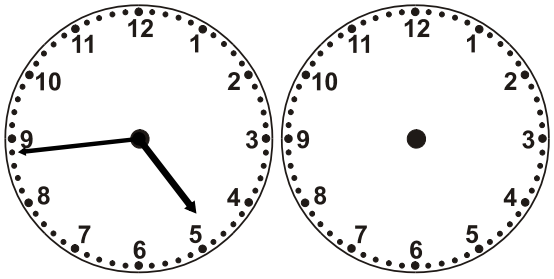

What time will it be in 4 hours 29 minutes?

88.

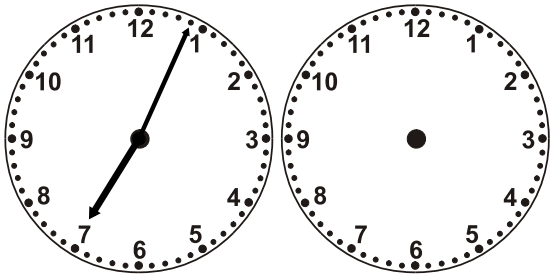

What time will it be in 1 hour 41 minutes?

89.

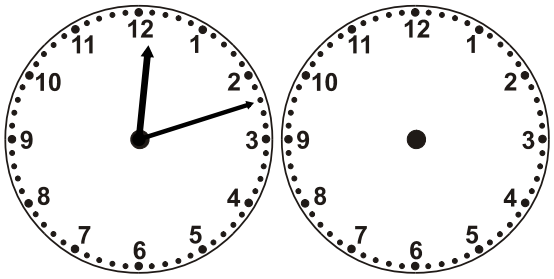

What time will it be in 4 hours 42 minutes?

90.

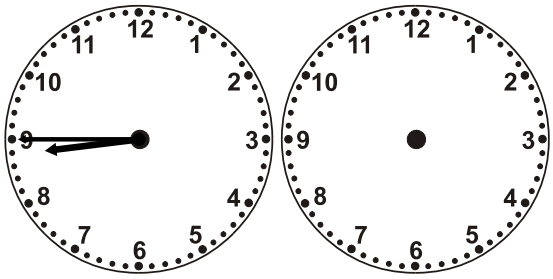

What time will it be in 4 hours 35 minutes?

Draw the clock hands to show the passage of time.

91.

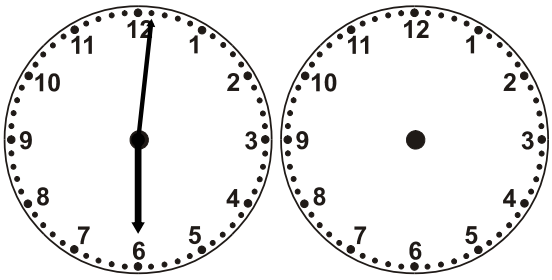

What time will it be in 1 hour 37 minutes?

92.

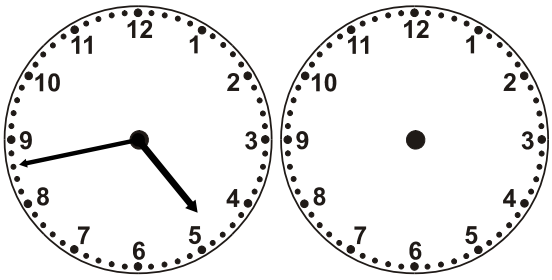

What time will it be in 4 hours 52 minutes?

93.

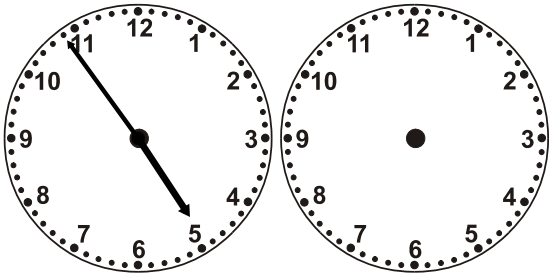

What time will it be in 3 hours 15 minutes?

94.

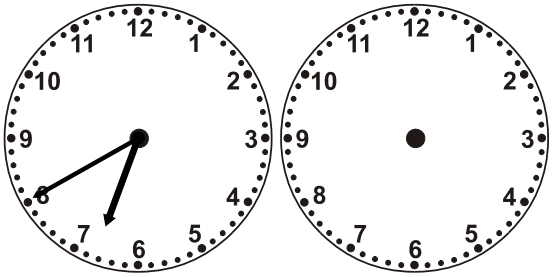

What time will it be in 2 hours 32 minutes?

95.

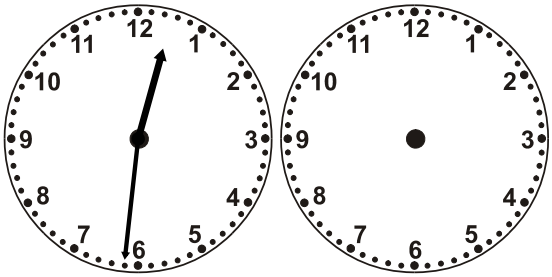

What time will it be in 1 hour 39 minutes?

96.

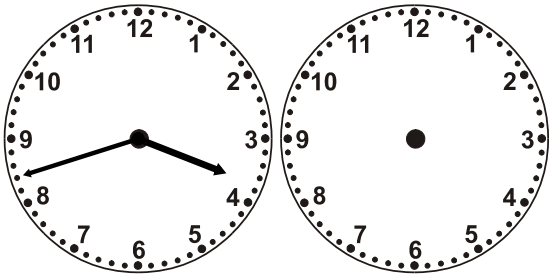

What time will it be in 5 hours 10 minutes?

97.

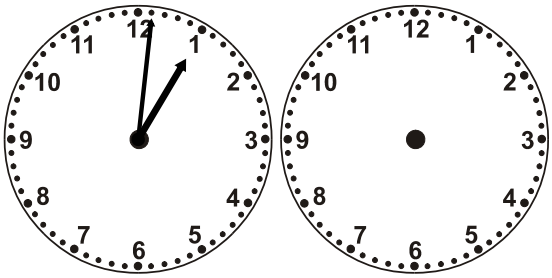

What time will it be in 5 hours 11 minutes?

98.

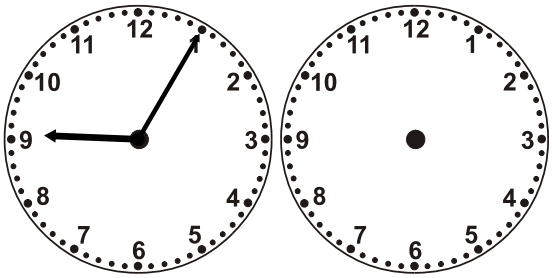

What time will it be in 2 hours 50 minutes?

99.

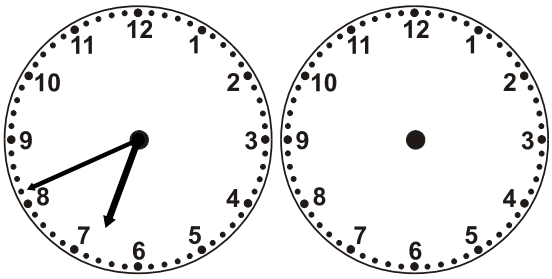

What time will it be in 5 hours 36 minutes?

100.

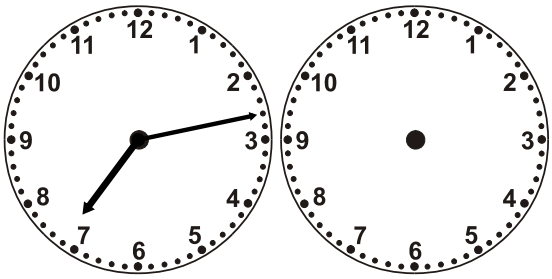

What time will it be in 4 hours 18 minutes?