Name: 11/2/2008

Show the time for each clock.

1.

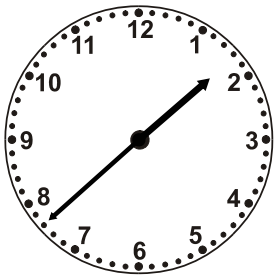

1:38

2.

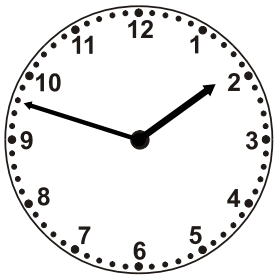

1:48

3.

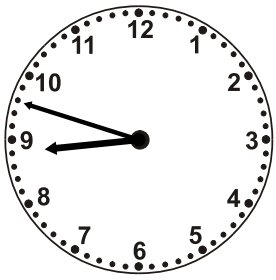

8:48

4.

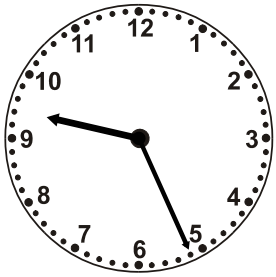

9:26

5.

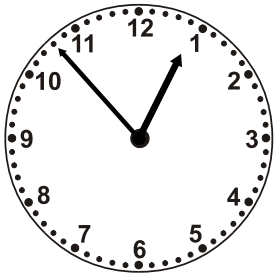

12:53

6.

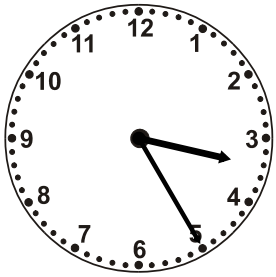

3:25

7.

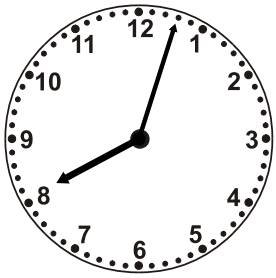

8:03

8.

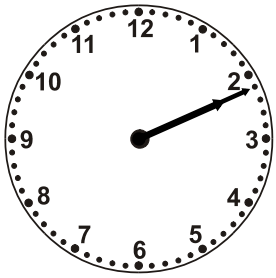

2:11

9.

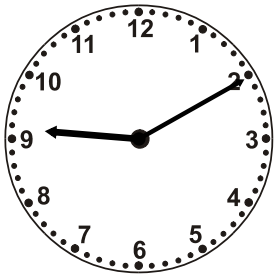

9:10

10.

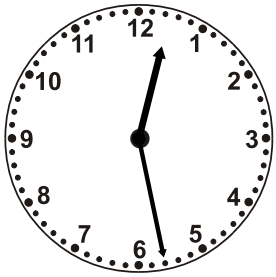

12:28

Show the time for each clock.

11.

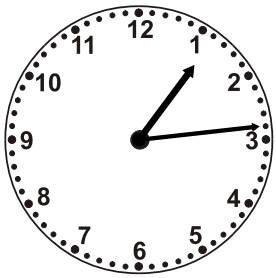

1:14

12.

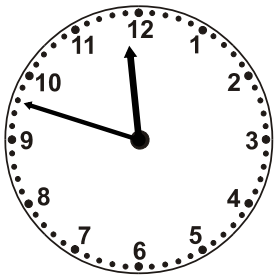

11:48

13.

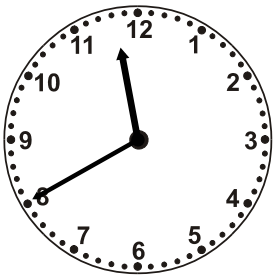

11:40

14.

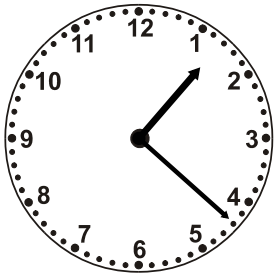

1:22

15.

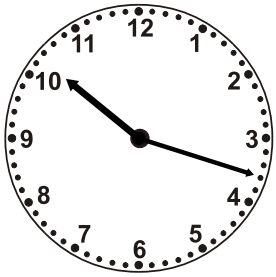

10:18

16.

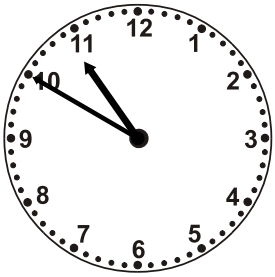

10:50

17.

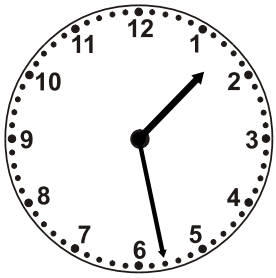

1:28

18.

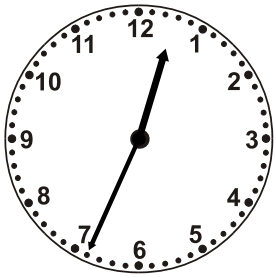

12:34

19.

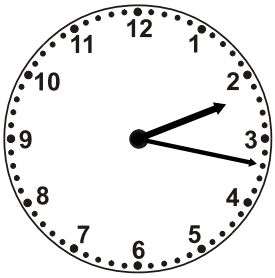

2:17

20.

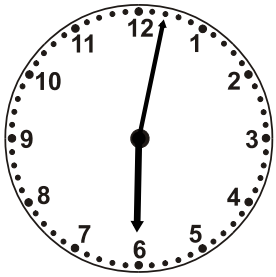

6:02

Show the time for each clock.

21.

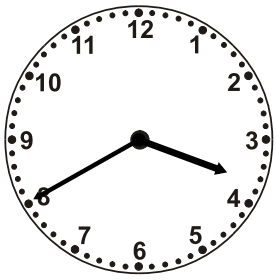

3:40

22.

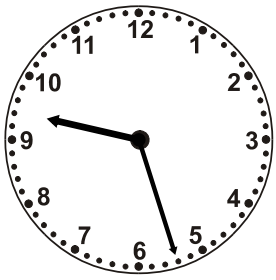

9:27

23.

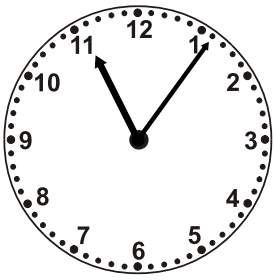

11:06

24.

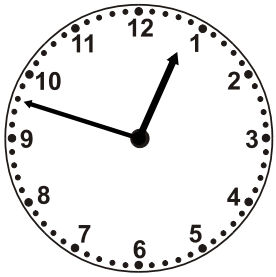

12:48

25.

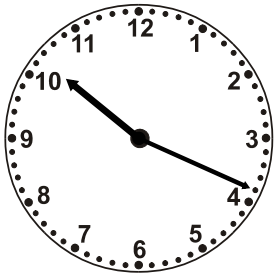

10:19

26.

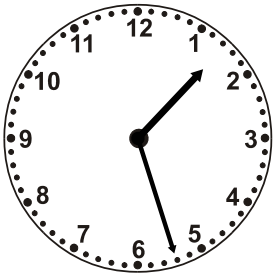

1:27

27.

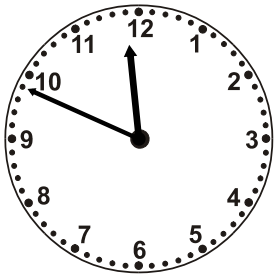

11:49

28.

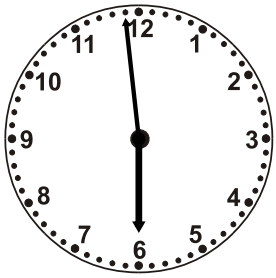

5:59

29.

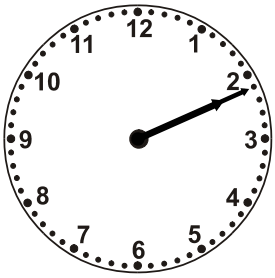

2:11

30.

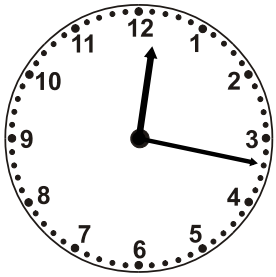

12:17

Show the time for each clock.

31.

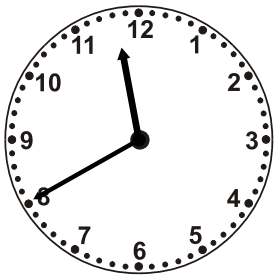

11:40

32.

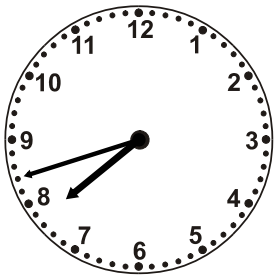

7:42

33.

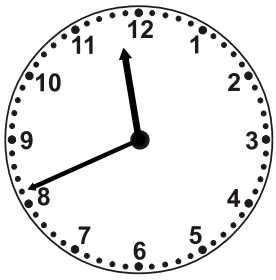

11:41

34.

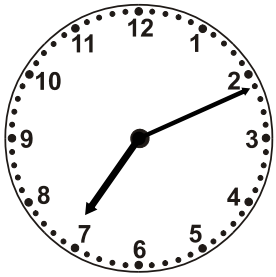

7:11

35.

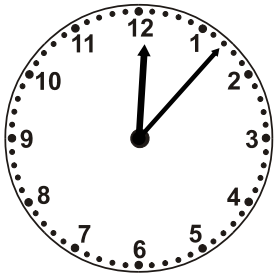

12:07

36.

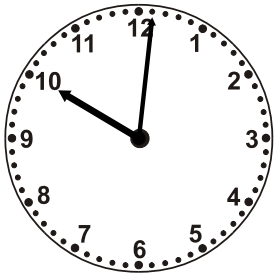

10:01

37.

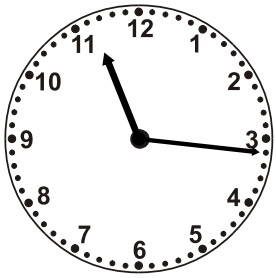

11:16

38.

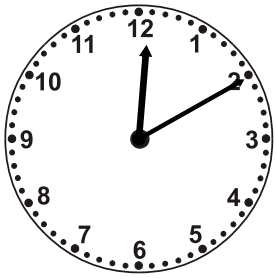

12:10

39.

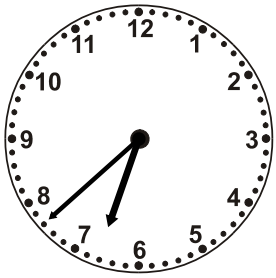

6:38

40.

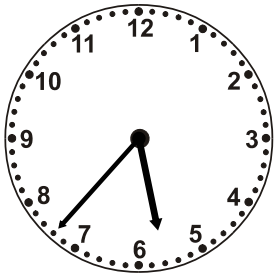

5:37

Show the time for each clock.

41.

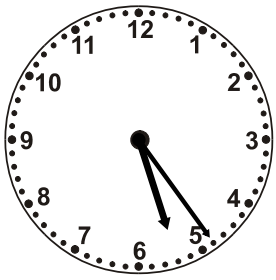

5:24

42.

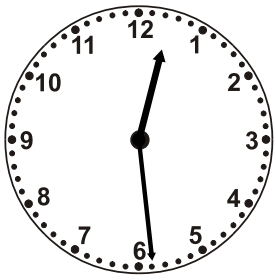

12:29

43.

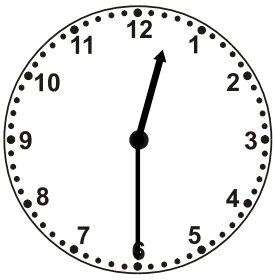

12:30

44.

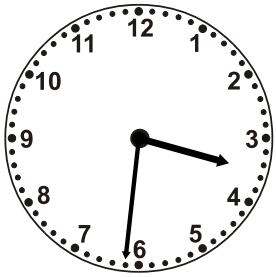

3:31

45.

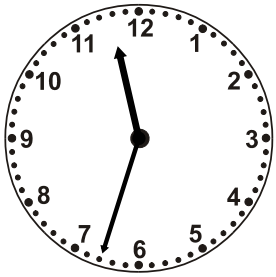

11:33

46.

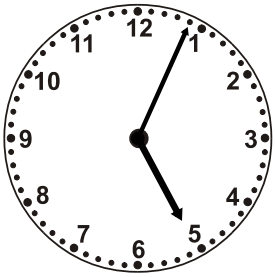

5:04

47.

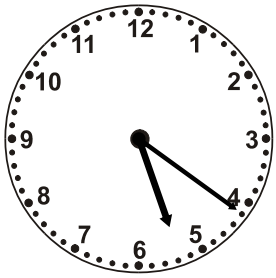

5:21

48.

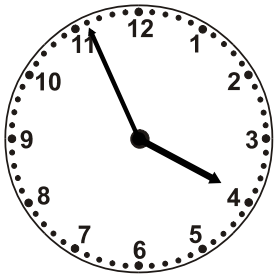

3:56

49.

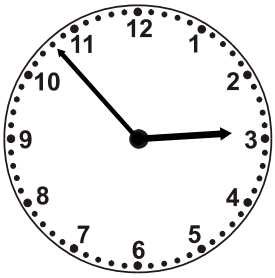

2:53

50.

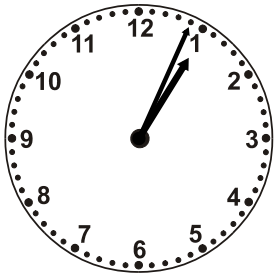

1:04

Draw the clock hands to show the passage of time.

51.

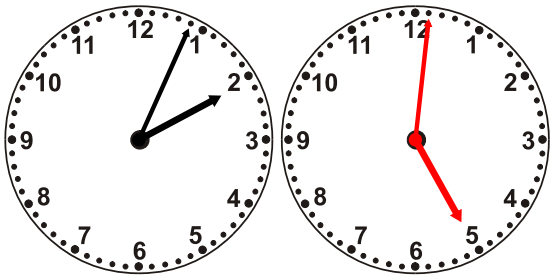

What time will it be in 2 hours 57 minutes?

52.

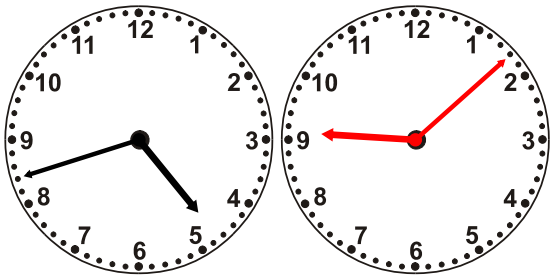

What time will it be in 4 hours 26 minutes?

53.

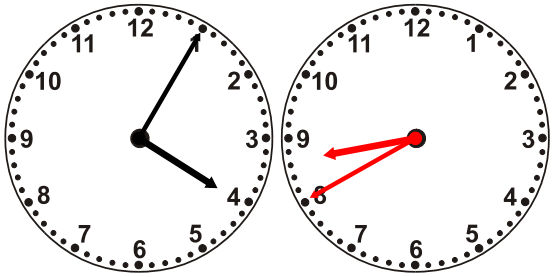

What time will it be in 4 hours 35 minutes?

54.

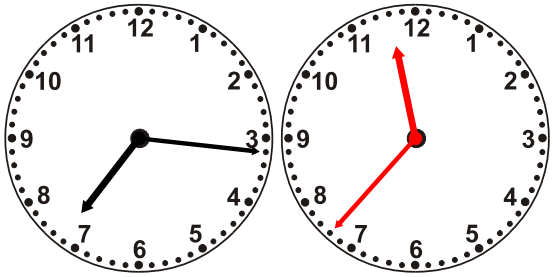

What time will it be in 4 hours 21 minutes?

55.

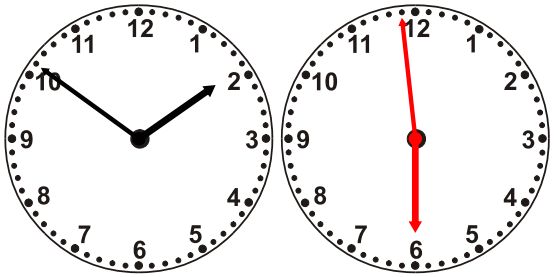

What time will it be in 4 hours 8 minutes?

56.

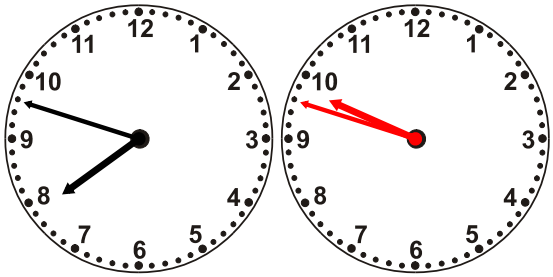

What time will it be in 2 hours 0 minutes?

57.

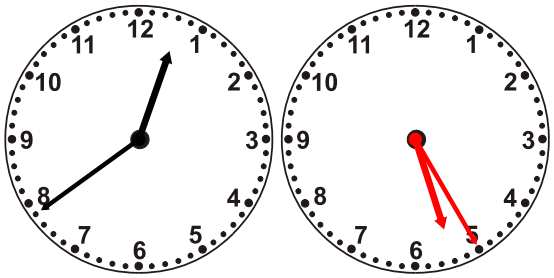

What time will it be in 4 hours 46 minutes?

58.

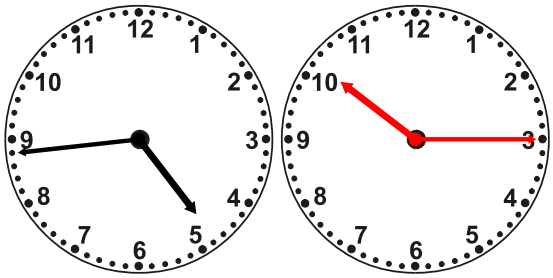

What time will it be in 5 hours 31 minutes?

59.

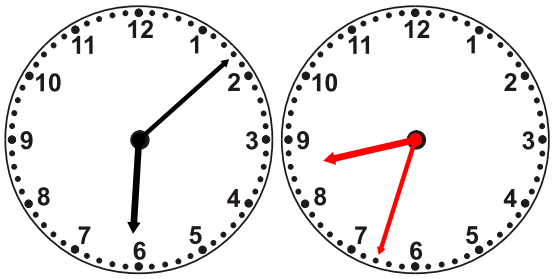

What time will it be in 2 hours 25 minutes?

60.

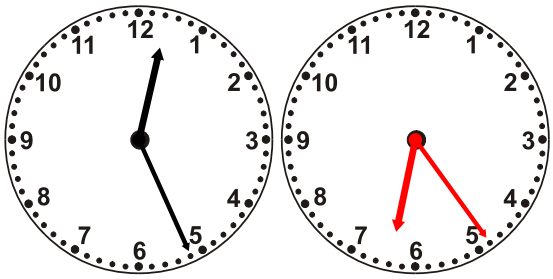

What time will it be in 5 hours 58 minutes?

Draw the clock hands to show the passage of time.

61.

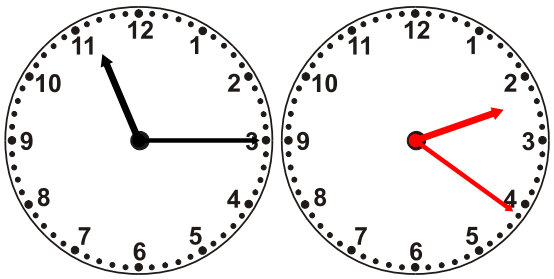

What time will it be in 3 hours 6 minutes?

62.

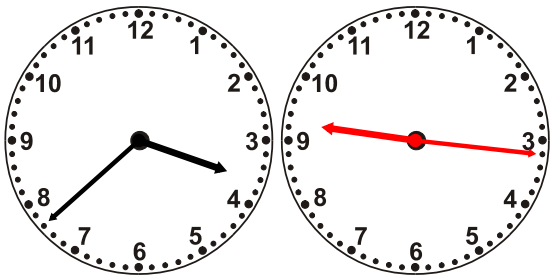

What time will it be in 5 hours 38 minutes?

63.

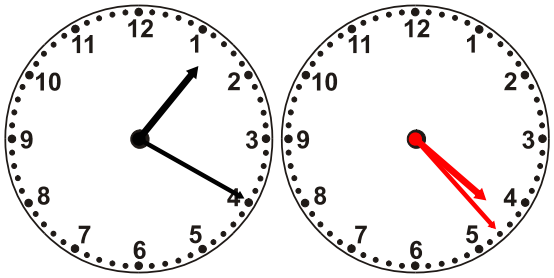

What time will it be in 3 hours 3 minutes?

64.

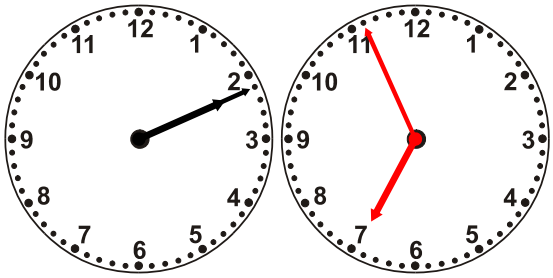

What time will it be in 4 hours 45 minutes?

65.

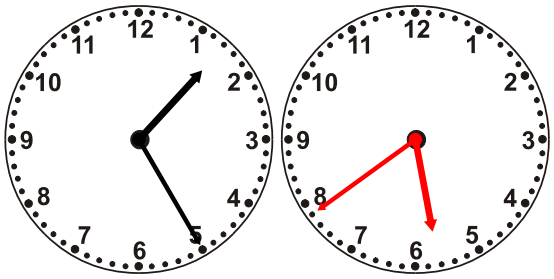

What time will it be in 4 hours 14 minutes?

66.

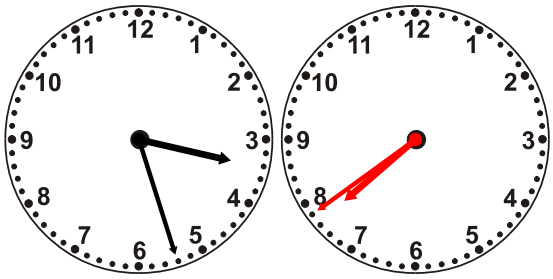

What time will it be in 4 hours 12 minutes?

67.

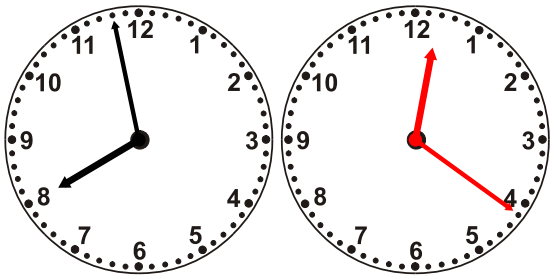

What time will it be in 4 hours 23 minutes?

68.

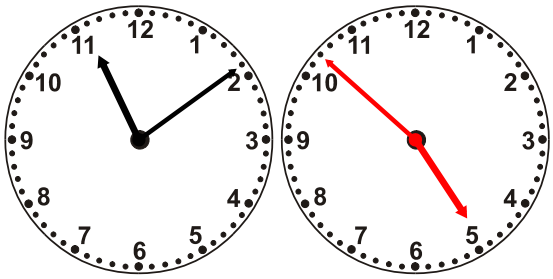

What time will it be in 5 hours 43 minutes?

69.

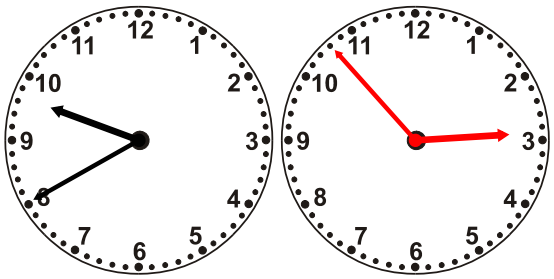

What time will it be in 5 hours 13 minutes?

70.

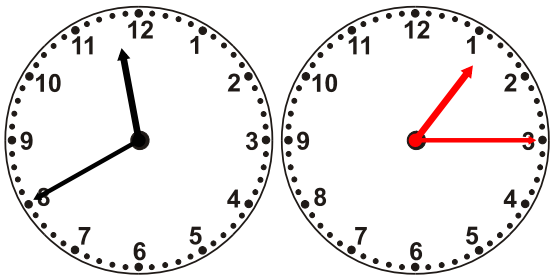

What time will it be in 1 hour 35 minutes?

Draw the clock hands to show the passage of time.

71.

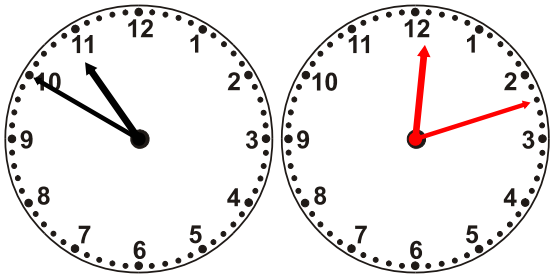

What time will it be in 1 hour 22 minutes?

72.

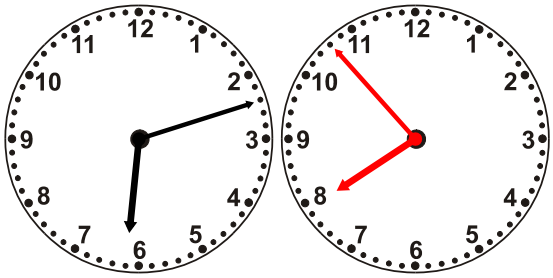

What time will it be in 1 hour 41 minutes?

73.

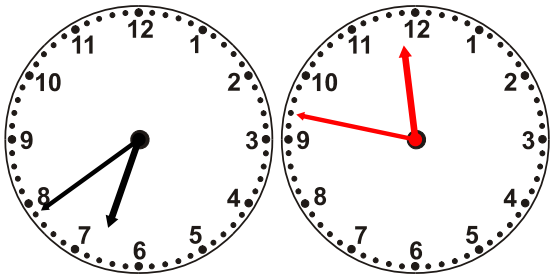

What time will it be in 5 hours 8 minutes?

74.

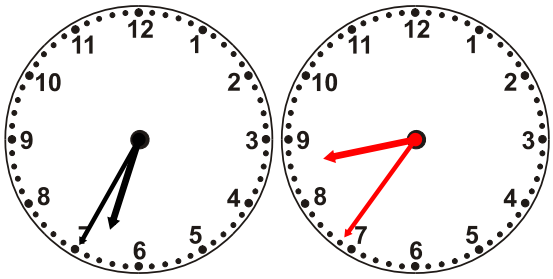

What time will it be in 2 hours 1 minute?

75.

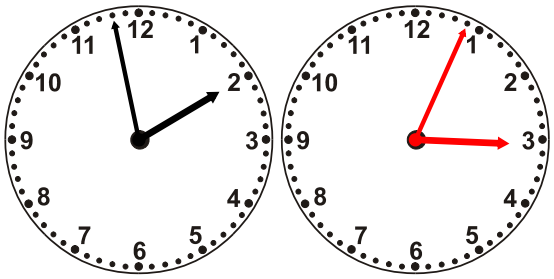

What time will it be in 1 hour 6 minutes?

76.

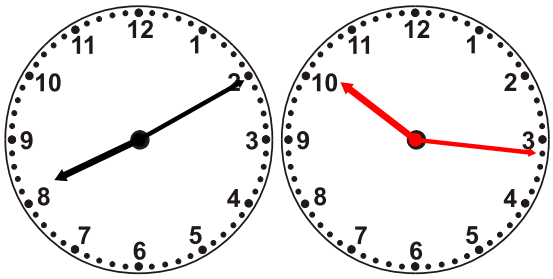

What time will it be in 2 hours 6 minutes?

77.

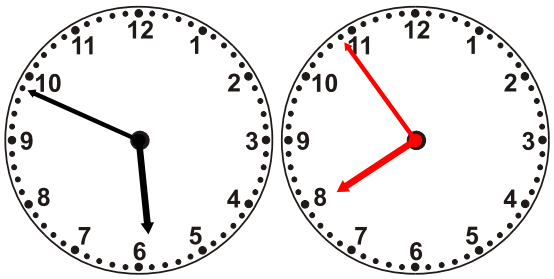

What time will it be in 2 hours 5 minutes?

78.

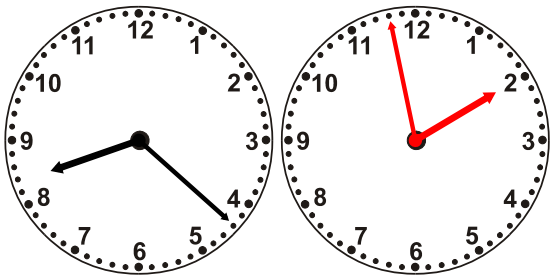

What time will it be in 5 hours 36 minutes?

79.

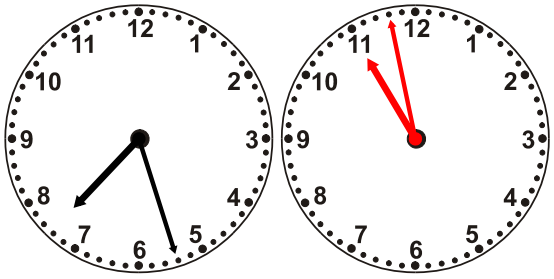

What time will it be in 3 hours 31 minutes?

80.

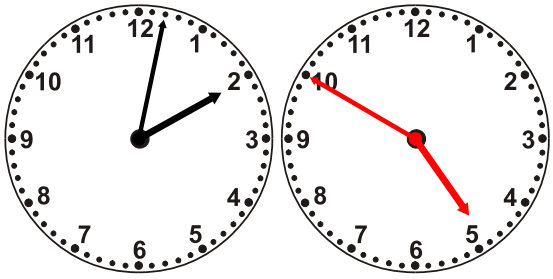

What time will it be in 2 hours 48 minutes?

Draw the clock hands to show the passage of time.

81.

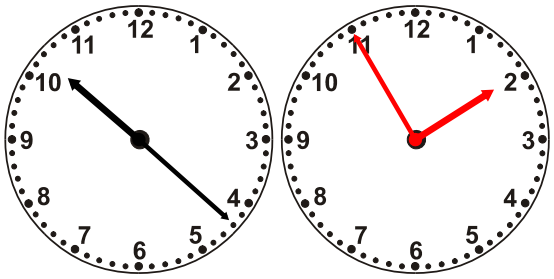

What time will it be in 3 hours 33 minutes?

82.

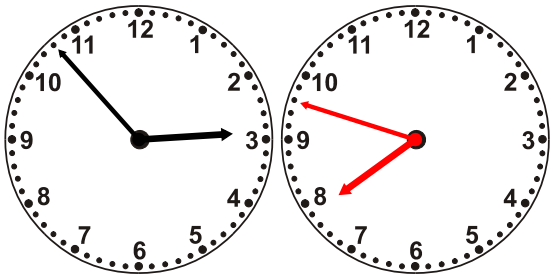

What time will it be in 4 hours 55 minutes?

83.

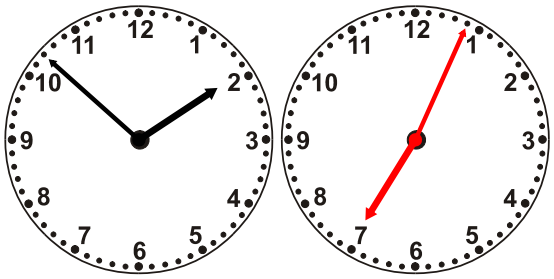

What time will it be in 5 hours 12 minutes?

84.

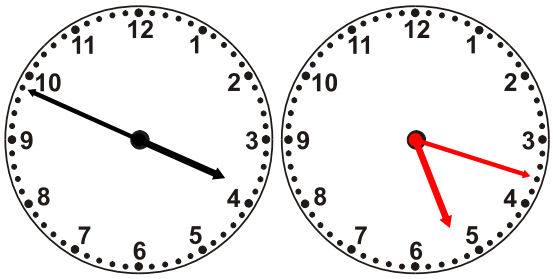

What time will it be in 1 hour 29 minutes?

85.

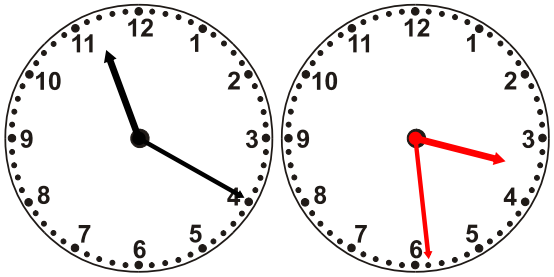

What time will it be in 4 hours 9 minutes?

86.

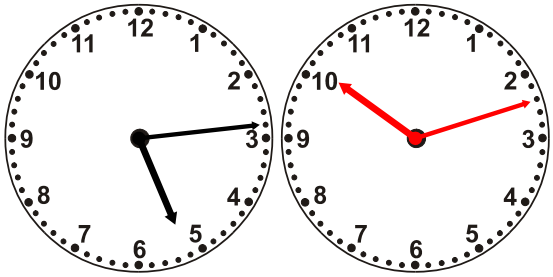

What time will it be in 4 hours 58 minutes?

87.

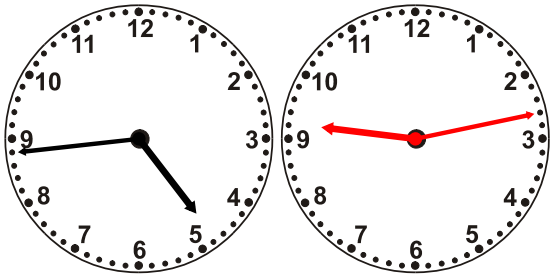

What time will it be in 4 hours 29 minutes?

88.

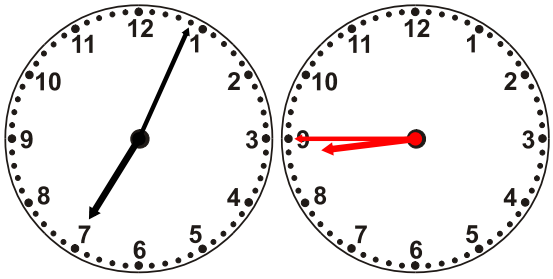

What time will it be in 1 hour 41 minutes?

89.

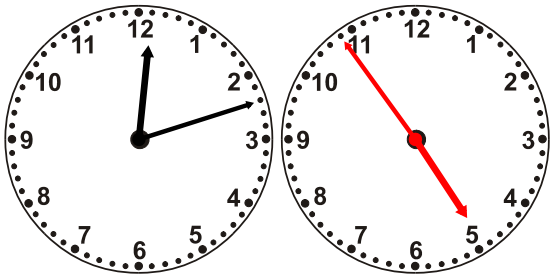

What time will it be in 4 hours 42 minutes?

90.

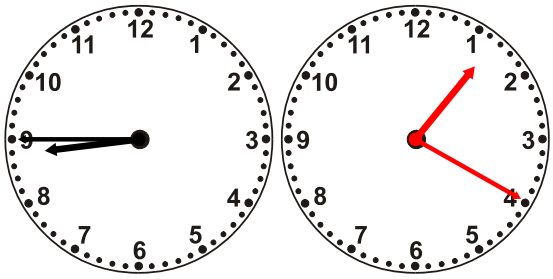

What time will it be in 4 hours 35 minutes?

Draw the clock hands to show the passage of time.

91.

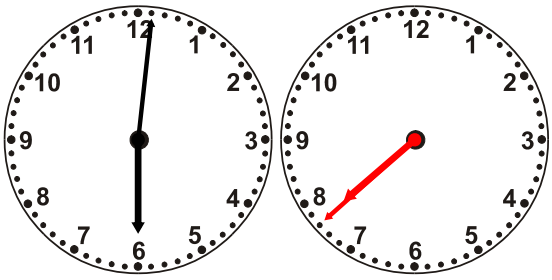

What time will it be in 1 hour 37 minutes?

92.

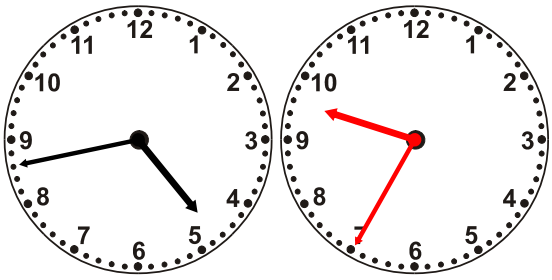

What time will it be in 4 hours 52 minutes?

93.

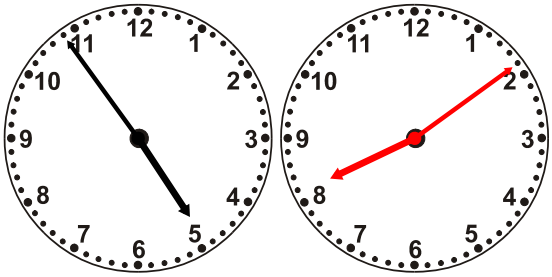

What time will it be in 3 hours 15 minutes?

94.

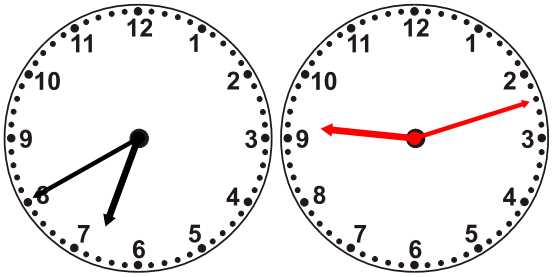

What time will it be in 2 hours 32 minutes?

95.

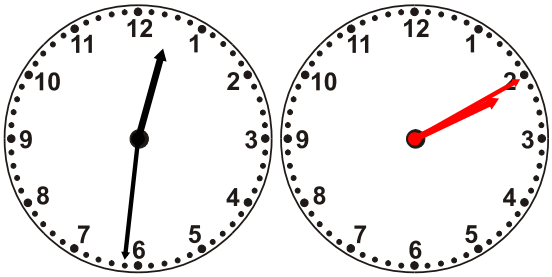

What time will it be in 1 hour 39 minutes?

96.

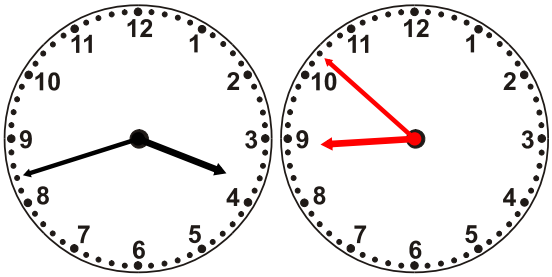

What time will it be in 5 hours 10 minutes?

97.

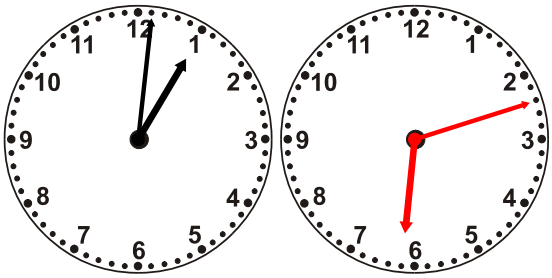

What time will it be in 5 hours 11 minutes?

98.

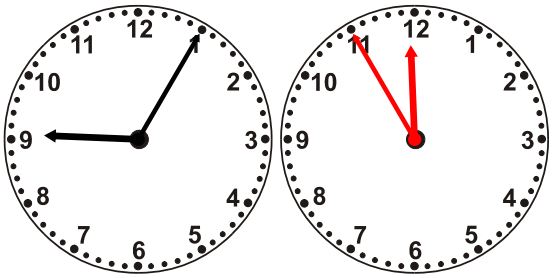

What time will it be in 2 hours 50 minutes?

99.

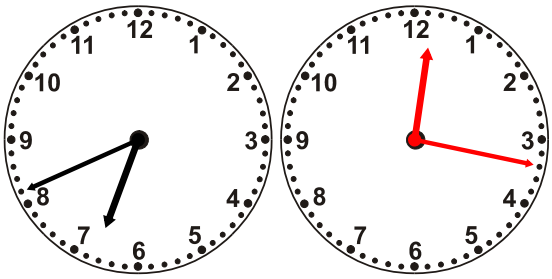

What time will it be in 5 hours 36 minutes?

100.

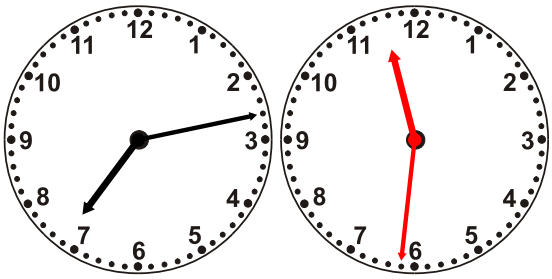

What time will it be in 4 hours 18 minutes?